1. Warren is thinking of a number.

- It is greater than 494.
- It is less than 558.
- It is even.

Which could be Warren's number?

Ⓐ 476

Ⓑ 503

Ⓒ 532

Ⓓ 562

230508

Use the table below to answer question 1.

Attendance at the Fair

Day	Number of People
Monday	2,937
Tuesday	2,963
Wednesday	2,669
Thursday	2,893

1. Attendance was recorded for each day at the fair.

On which day did the greatest number of people attend the fair?

Ⓐ Monday

Ⓑ Tuesday

Ⓒ Wednesday

Ⓓ Thursday

232363

1. Forrest collected 150 comic books.

He sorted all of the comic books into stacks.

Which shows the stacks Forrest could have?

Ⓐ 1 stack of 15 and 1 stack of 50

Ⓑ 1 stack of 1 and 10 stacks of 5

Ⓒ 10 stacks of 15

Ⓓ 100 stacks of 15

230526

Use the pictures below to answer question 1.

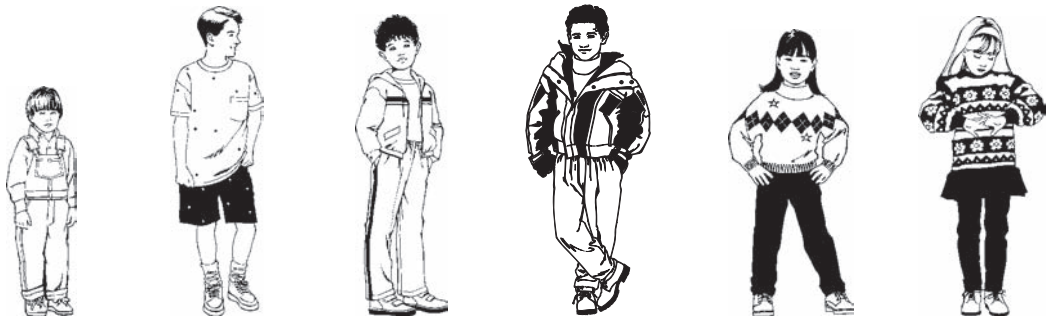

boy boy boy boy girl girl

1. Abby has 6 cousins.

- 4 are boys
- 2 are girls

What fraction of Abby's cousins is girls?

Ⓐ $\frac{2}{6}$

Ⓑ $\frac{2}{4}$

Ⓒ $\frac{4}{6}$

Ⓓ $\frac{6}{2}$

232364

Use the pictures below to answer question 1.

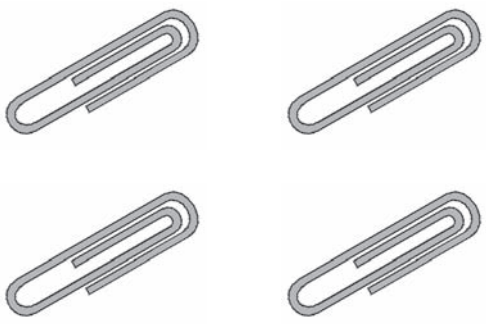

1. Tim had 4 paperclips.

He gave 2 paperclips to a friend.

What fraction of the paperclips did Tim give to a friend?

Ⓐ $\frac{1}{4}$

Ⓑ $\frac{1}{2}$

Ⓒ $\frac{2}{3}$

Ⓓ $\frac{2}{2}$

MCA-II Item Sampler Answer Key
Grade 3 Mathematics

Item #	Correct Answer	Item Type	Strand	Sub-Strand	Benchmark	Cognitive Level
230508	C	MC	II	A	1	B
232363	B	MC	II	A	1	A
230526	C	MC	II	A	2	B
232364	A	MC	II	A	3	B
230536	B	MC	II	A	3	B